Math 156: Misleading Graphs

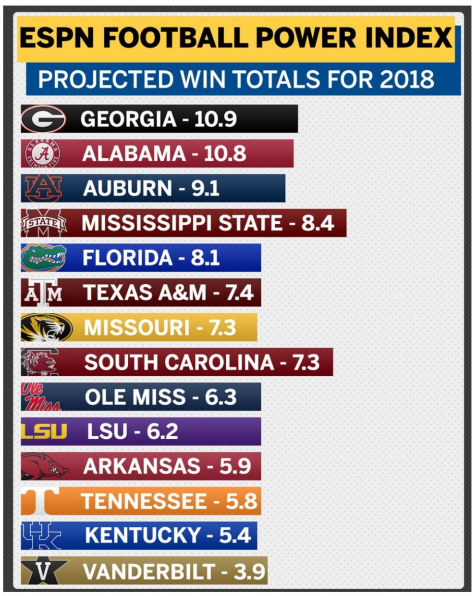

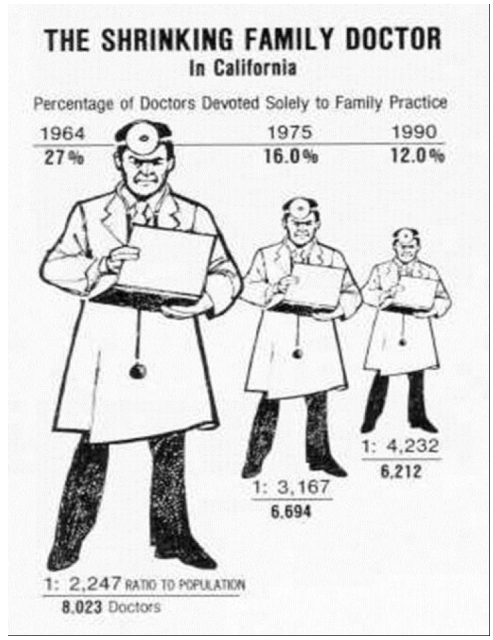

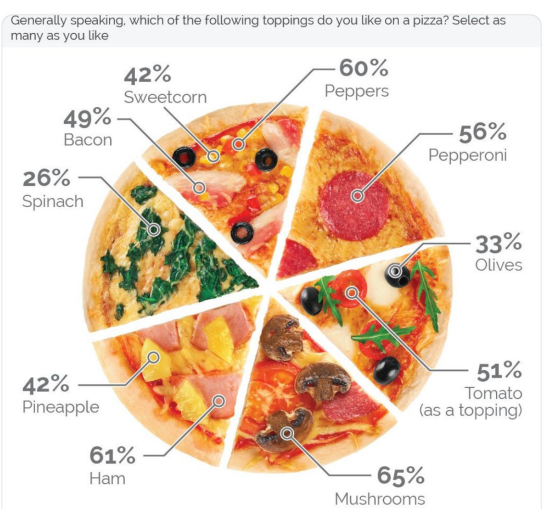

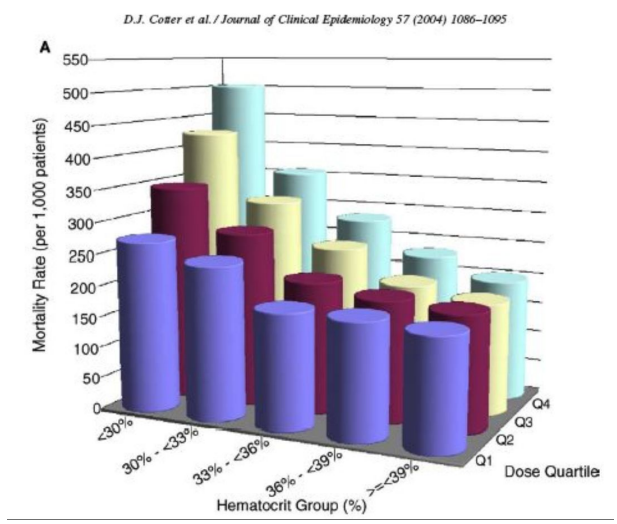

Give the <u>main</u> reason that each of the following graphs is badly designed.

Image credits:
Top left is from ESPN website via https://twitter.com/SECNetwork/status/982275514344722433.
Top right is from the Los Angeles Times (August 5, 1979, page 3).
Bottom left is from https://yougov.co.uk/topics/politics/articles-reports/2017/03/06/does-pineapple-belong-pizza .
Bottom right is from D.J. Cotter et al., Journal of Clinical Epidemiology 57 (2004) 1086-1095.

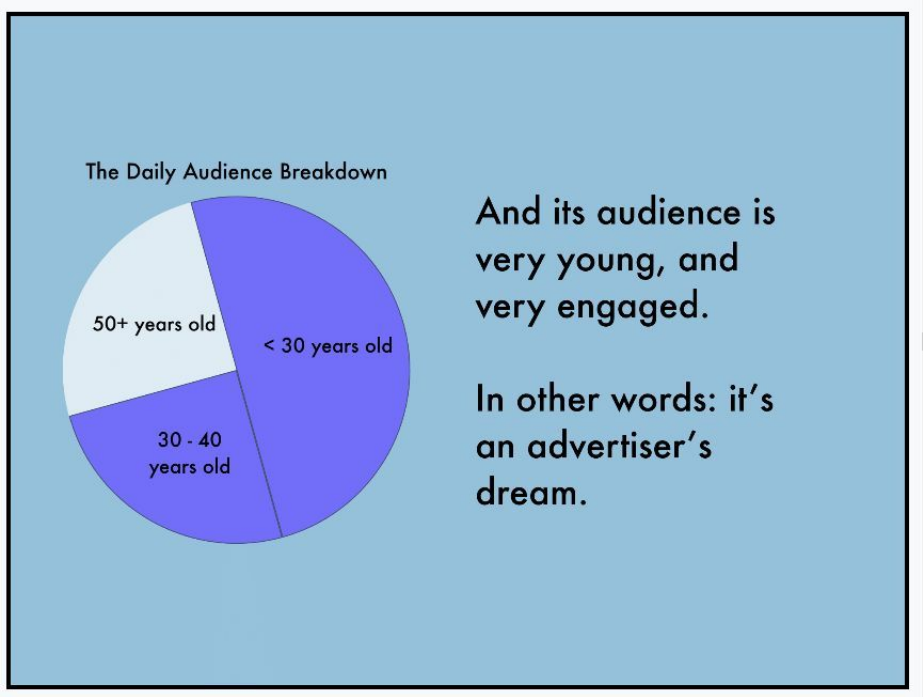

Image credits:
https://minesafetydisclosures.com/blog/newyorktimes